Very hard Spatial problems at high level.

Some of the items are solved by submissions. A full eight-score can give a very high IQ result.

First norm will be calculated after 30 submissions.

Two attempts allowed on all items. No fee.

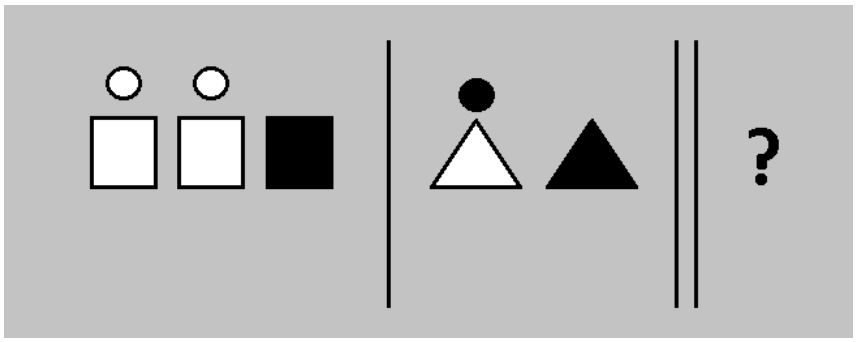

Spat-1

This is a form of equation. The first answer is given. But what should replace the question mark?

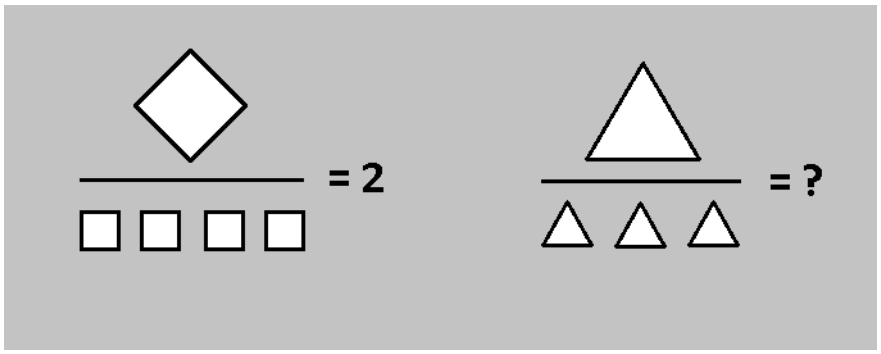

Spat - 2

The answer to the first question is 2. What is the answer for the second question?

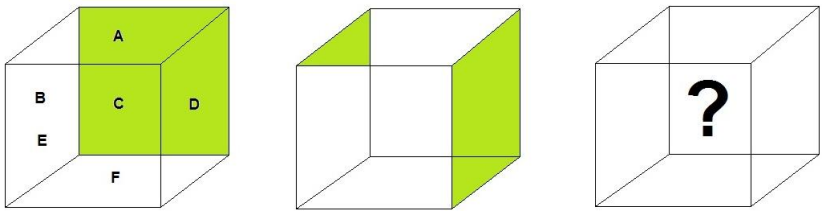

Spat -3

The green color is shifting place. Which letters will be covered with green in the last picture?

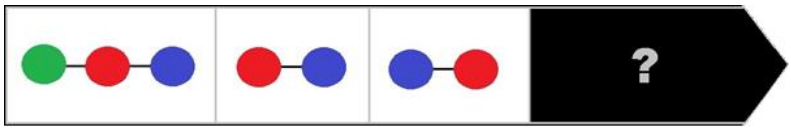

Spat - 4

Solve the answer for the last picture.

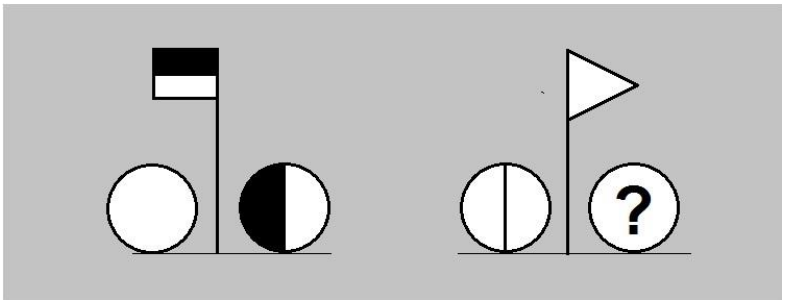

Spat - 5

Solve the answer for the last picture.

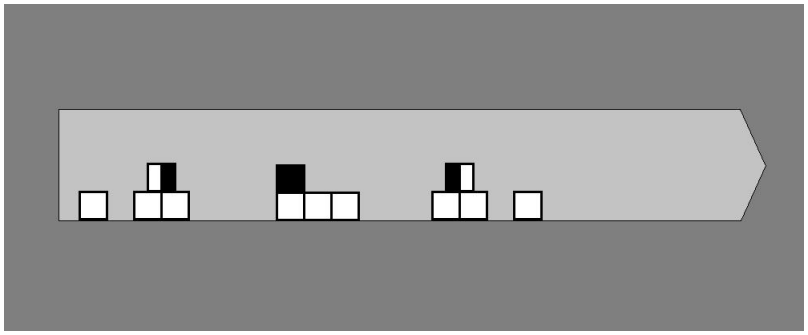

Spat - 6

Solve the answer for the last picture.

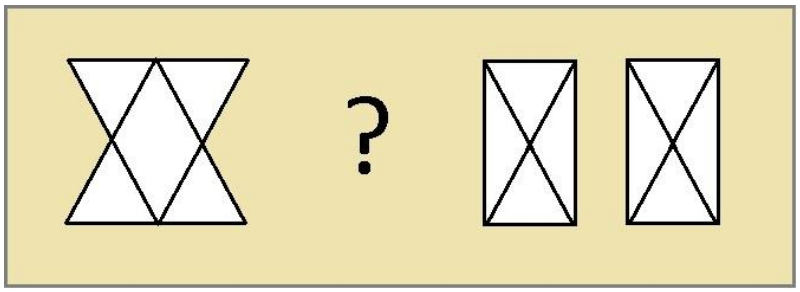

Spat - 7

Solve the answer for the questionmark.

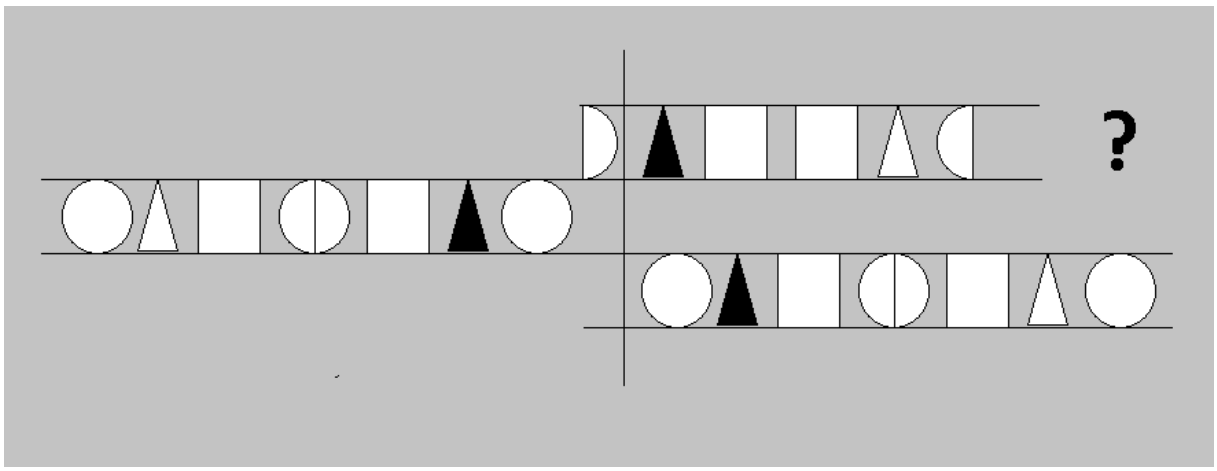

Spat - 8

One item are missing. And where should it fit?